Name _____

Date _____ Pd ____

Unit 1: Worksheet 2 - Reading Scales

For each of the following, write the scale reading, then the number of significant figures in the reading.

		Reading	SF's
1.	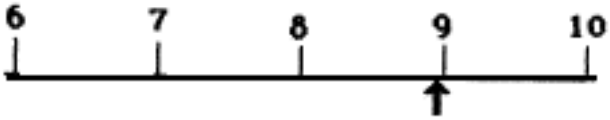	_____	_____
2.	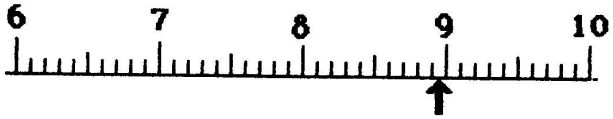	_____	_____
3.	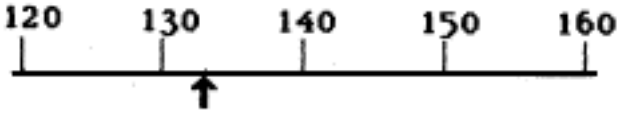	_____	_____
4.	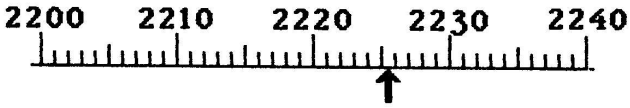	_____	_____
5.	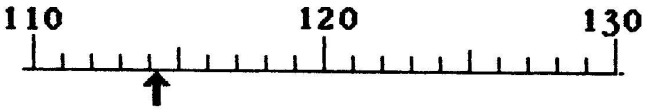	_____	_____
6.	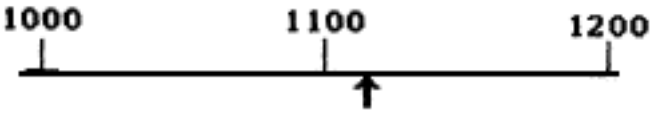	_____	_____
7.	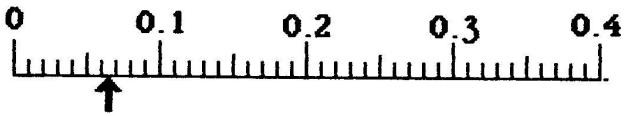	_____	_____
8.	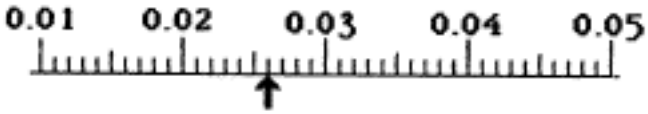	_____	_____

For each of the volume devices below record the scale reading and indicate the uncertainty in the measurement (± _____).

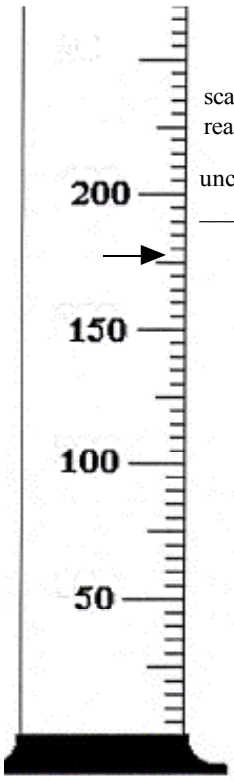

scale reading _____

uncertainty _____

9

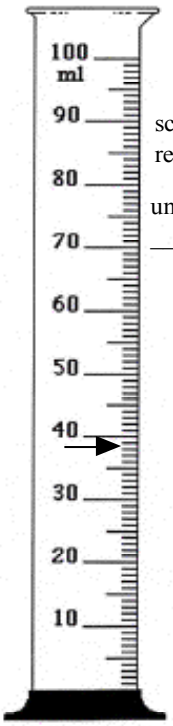

scale reading _____

uncertainty _____

10

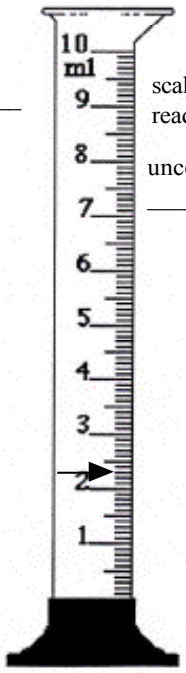

scale reading _____

uncertainty _____

11

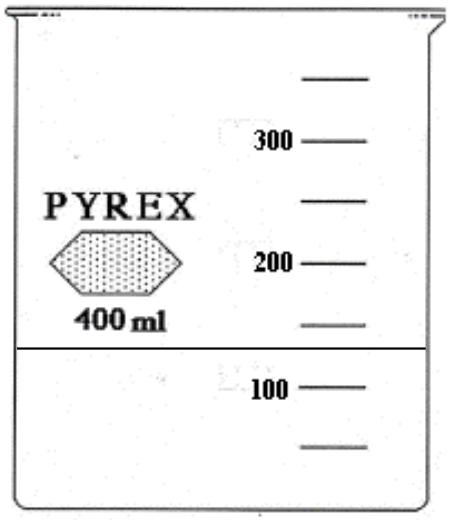

12

scale reading _____

uncertainty _____

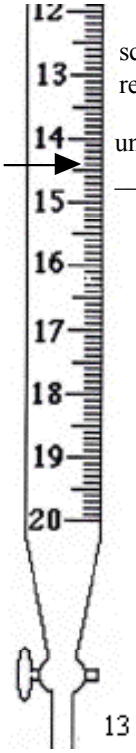

scale reading _____

uncertainty _____

13